NAME _____

Mathematics

Worksheets

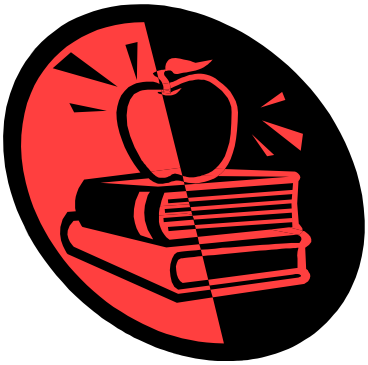

For

Infants

NAME _____

NAME _____

Count the gold coins.

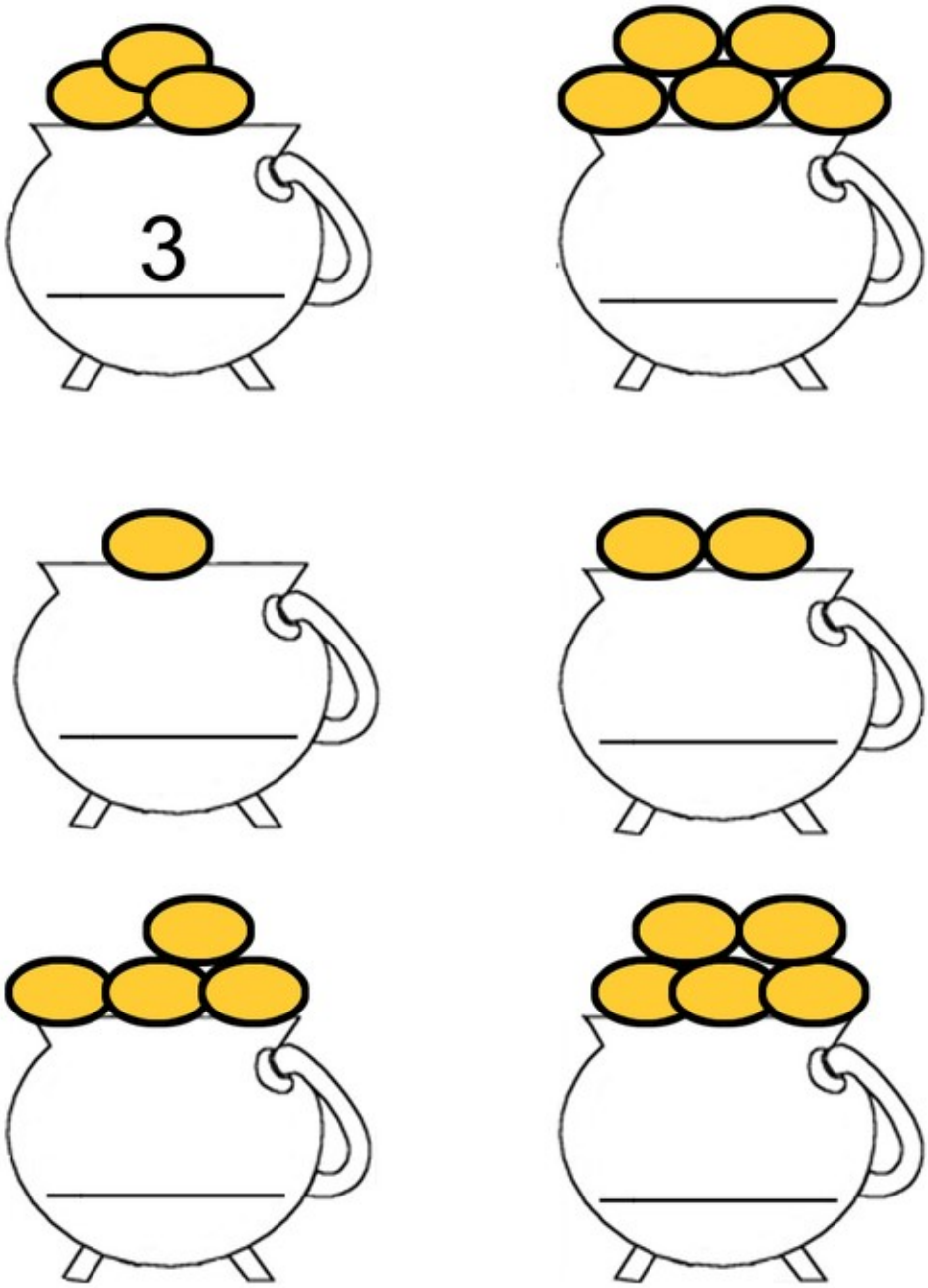

twistynoodle.com

NAME _____

Count and Color

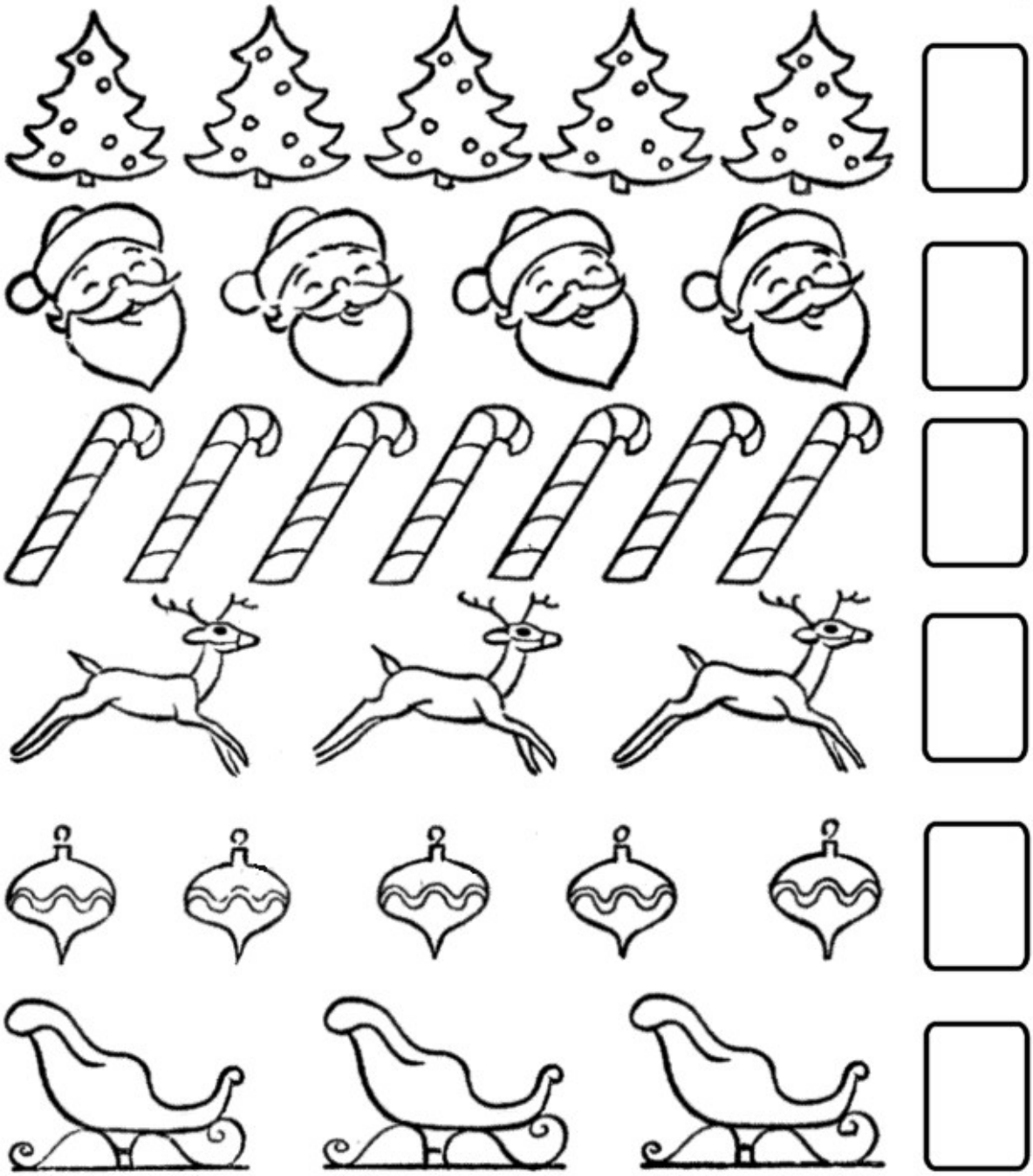

HOW MANY ITEMS ARE IN EACH ROW?
WRITE THE NUMBER IN THE SQUARES.

NAME _____

2-

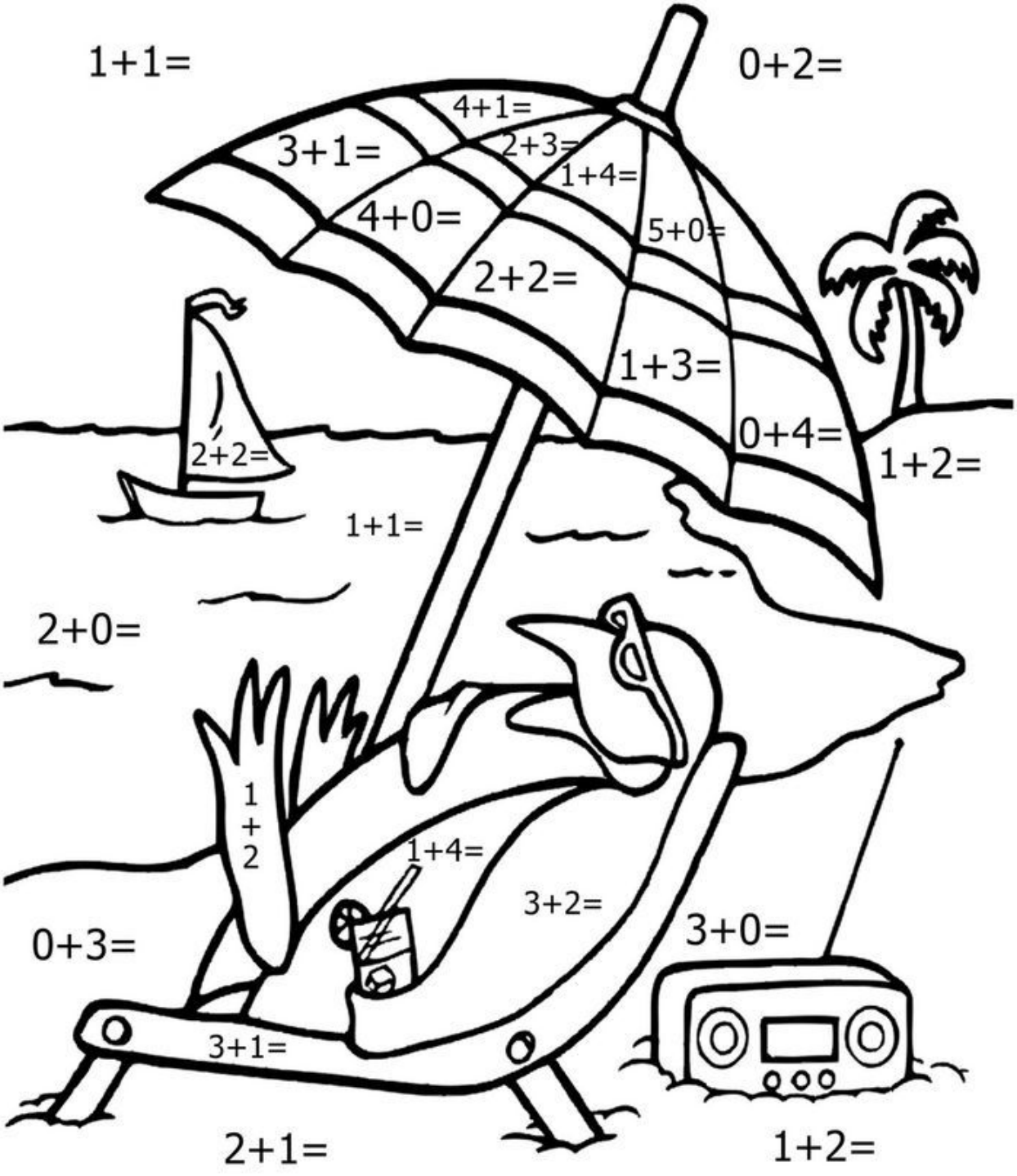

Blue 3-Yellow 4-Red 5-Green

NAME _____

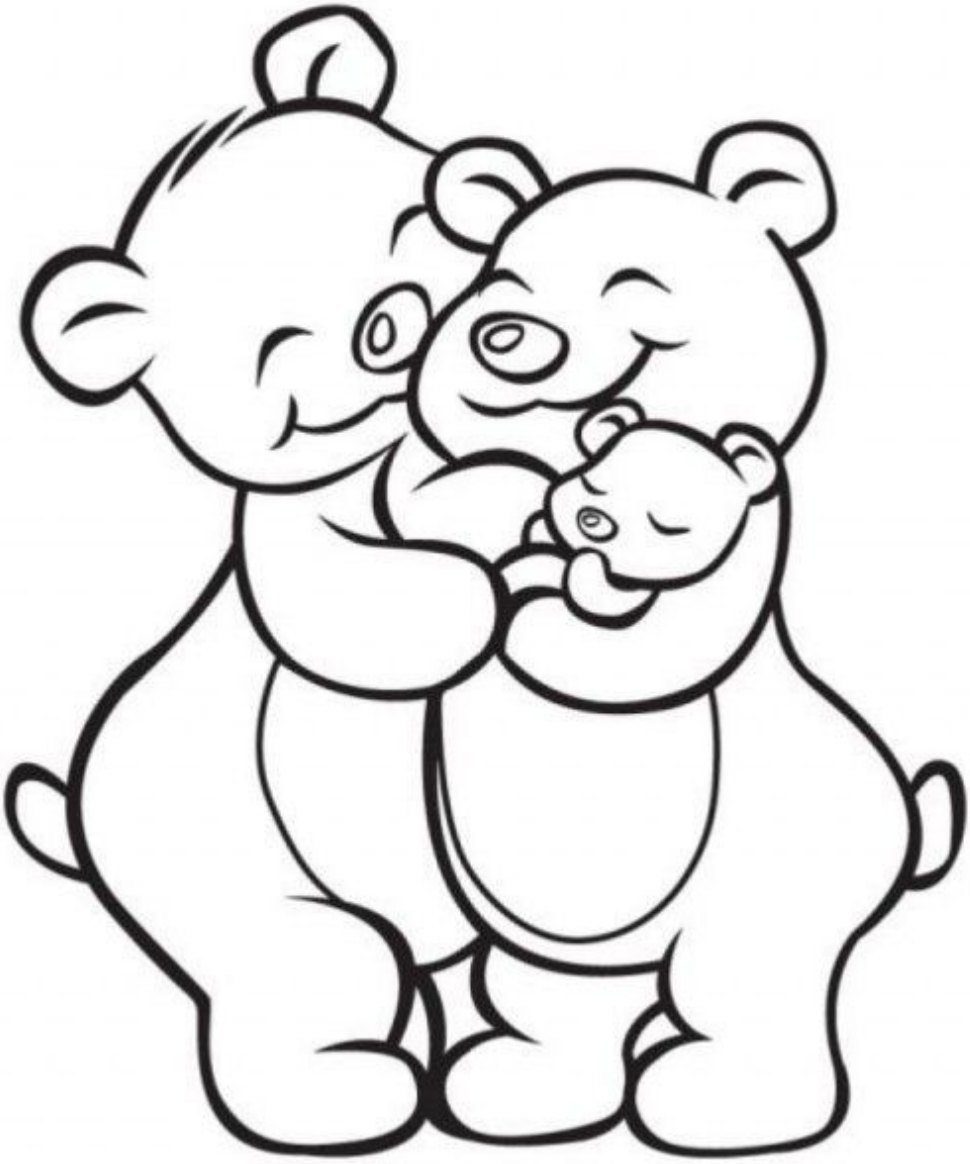

How many bears do you see?

_____

NAME _____

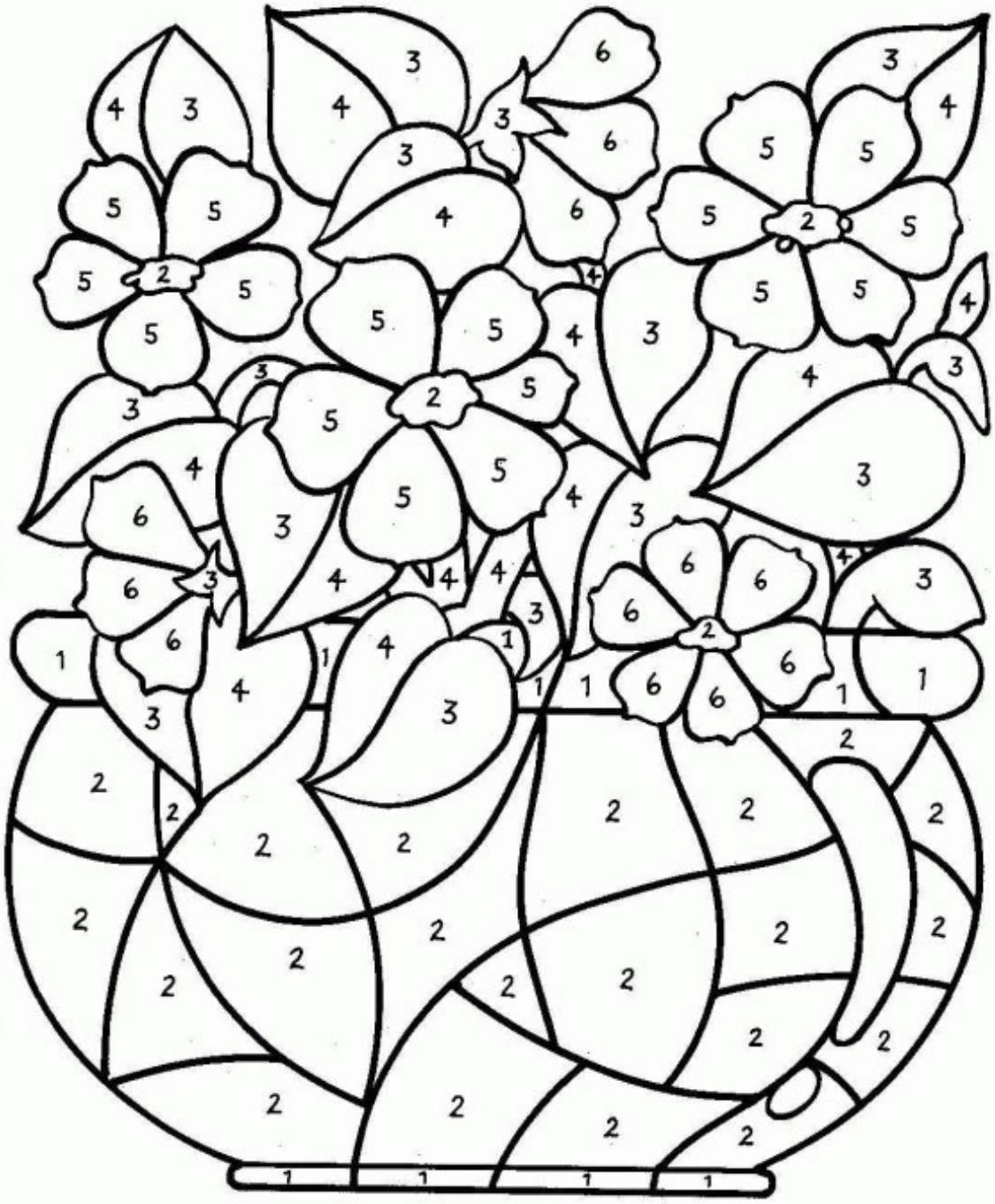

1. Red 2. Yellow 3. Light Green 4. Dark Green 5. Blue 6. Purple

NAME _____

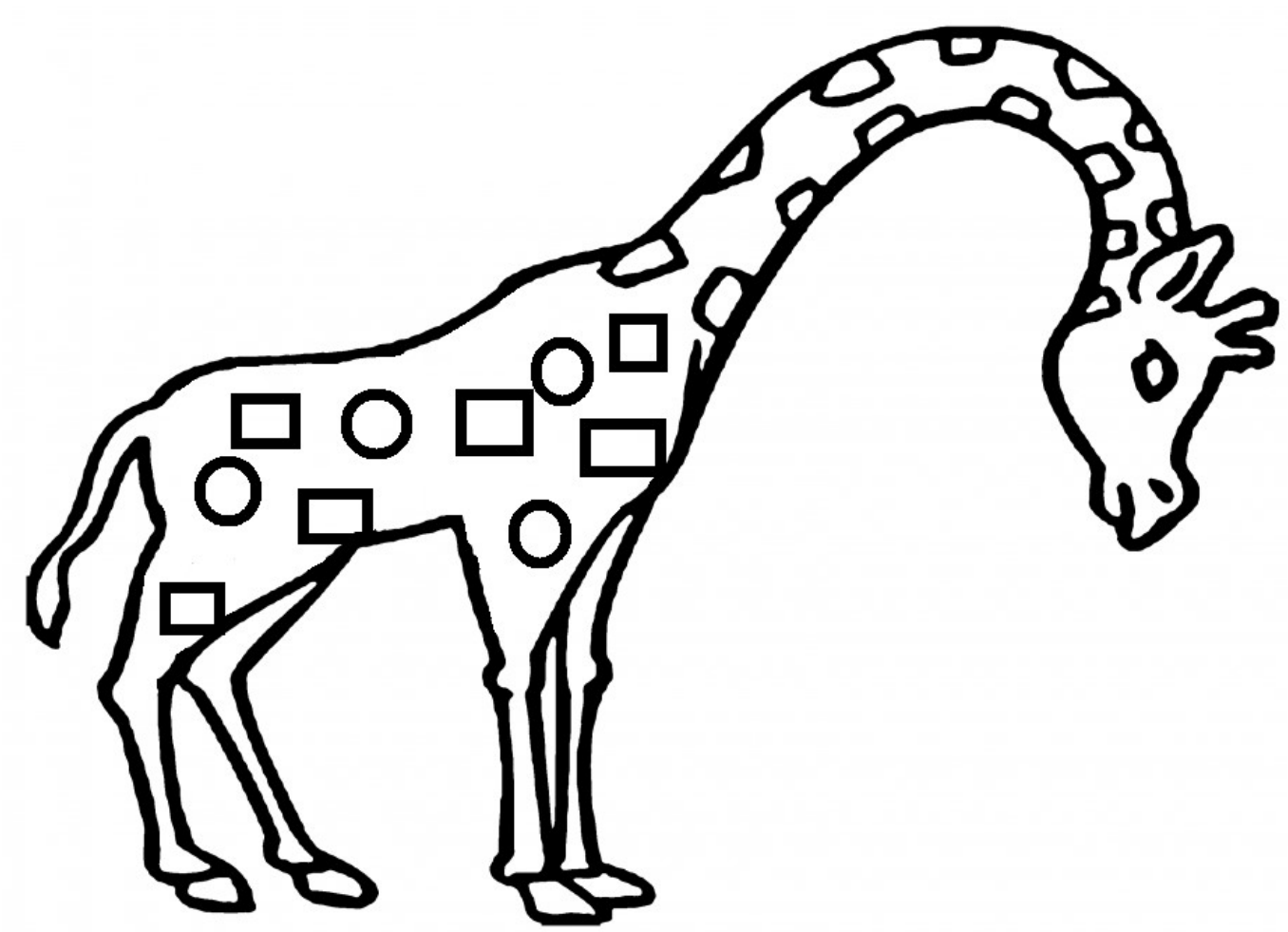

How many circles do you see? _____

How many squares do you see? _____

NAME _____

KidZone.ws

Grade 1 addition

Name: _____

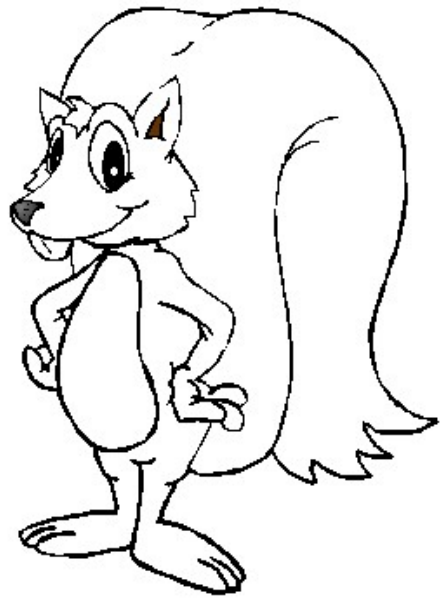

Add the numbers in each leaf.

7
+ 1
___

1
+ 1
___

4
+ 6
___

5
+ 2
___

7
+ 4
___

NAME _____

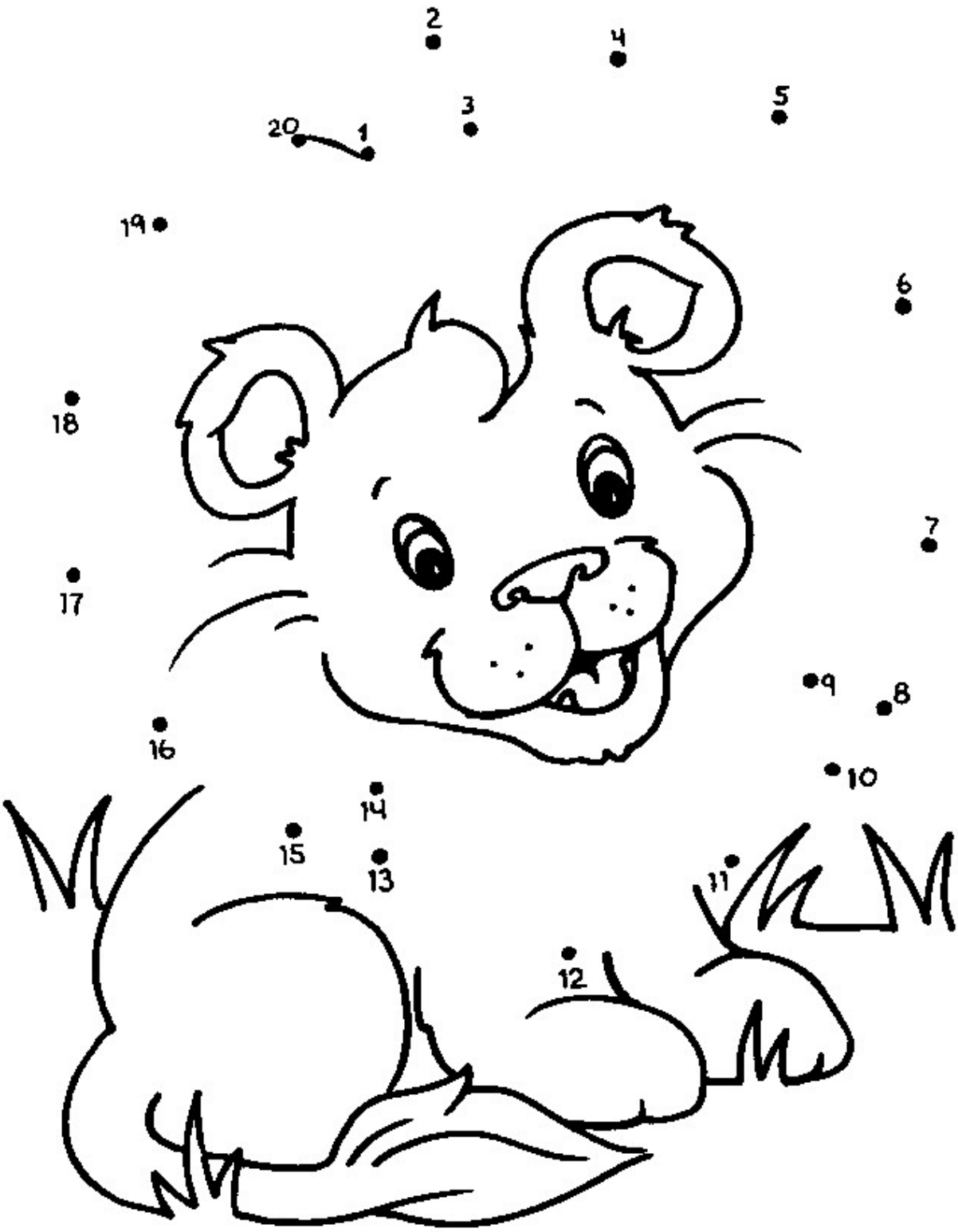

Connect the dots

NAME _____

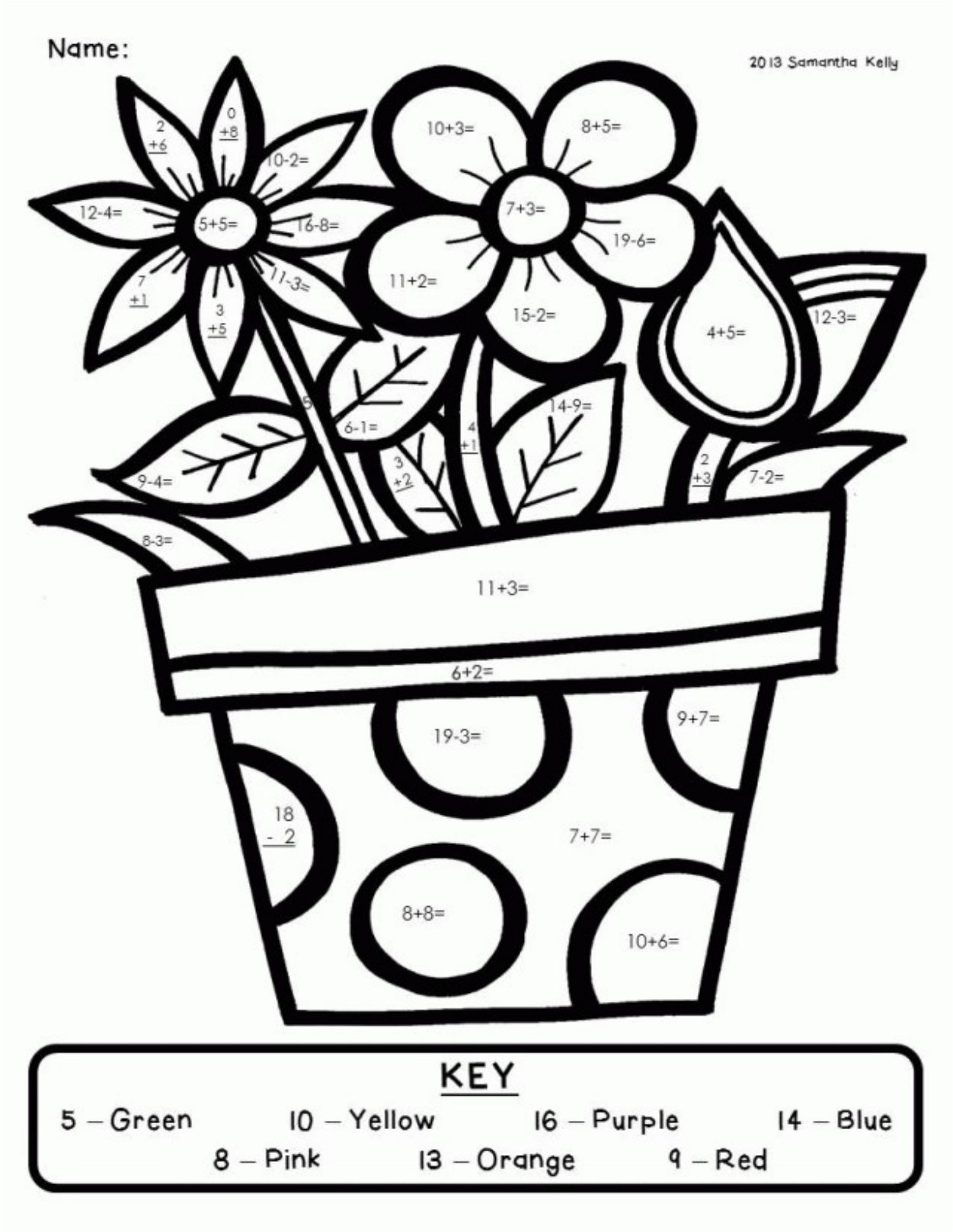
Name:
2013 Samantha Kelly
2 +6
0 +8
10-2=
12-4=
5+5=
16-8=
7 +1
11-3=
3 +5
10+3=
8+5=
7+3=
19-6=
11+2=
15-2=
4+5=
12-3=
6-1=
14-9=
4 +1
3 +2
2 +3
7-2=
9-4=
8-3=
11+3=
6+2=
19-3=
9+7=
18 - 2
7+7=
8+8=
10+6=
KEY
5 – Green
10 – Yellow
16 – Purple
14 – Blue
8 – Pink
13 – Orange
9 – Red

NAME _____

HOW MANY? CIRCLE THE RIGHT NUMBER.

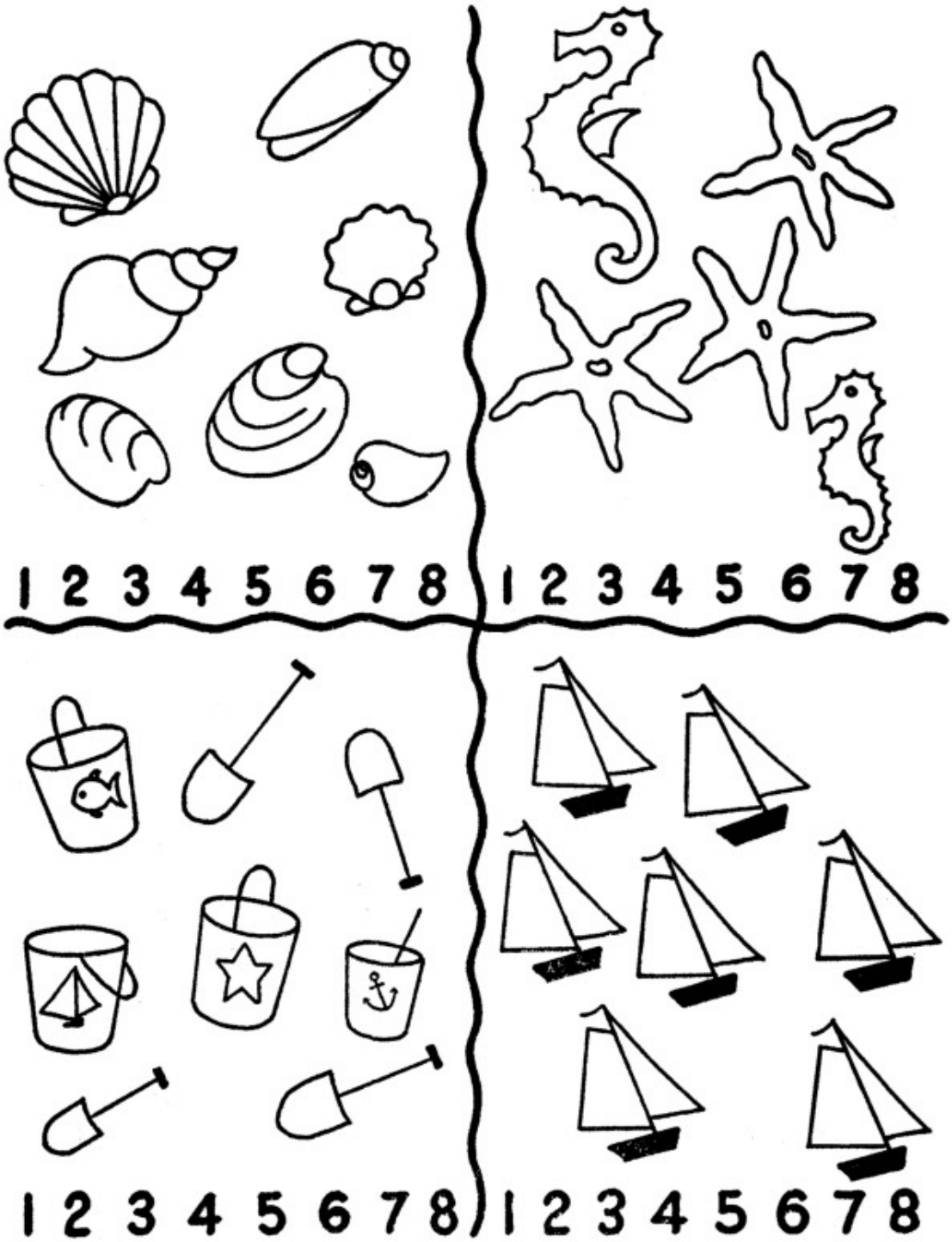

NAME _____

Connect the dots

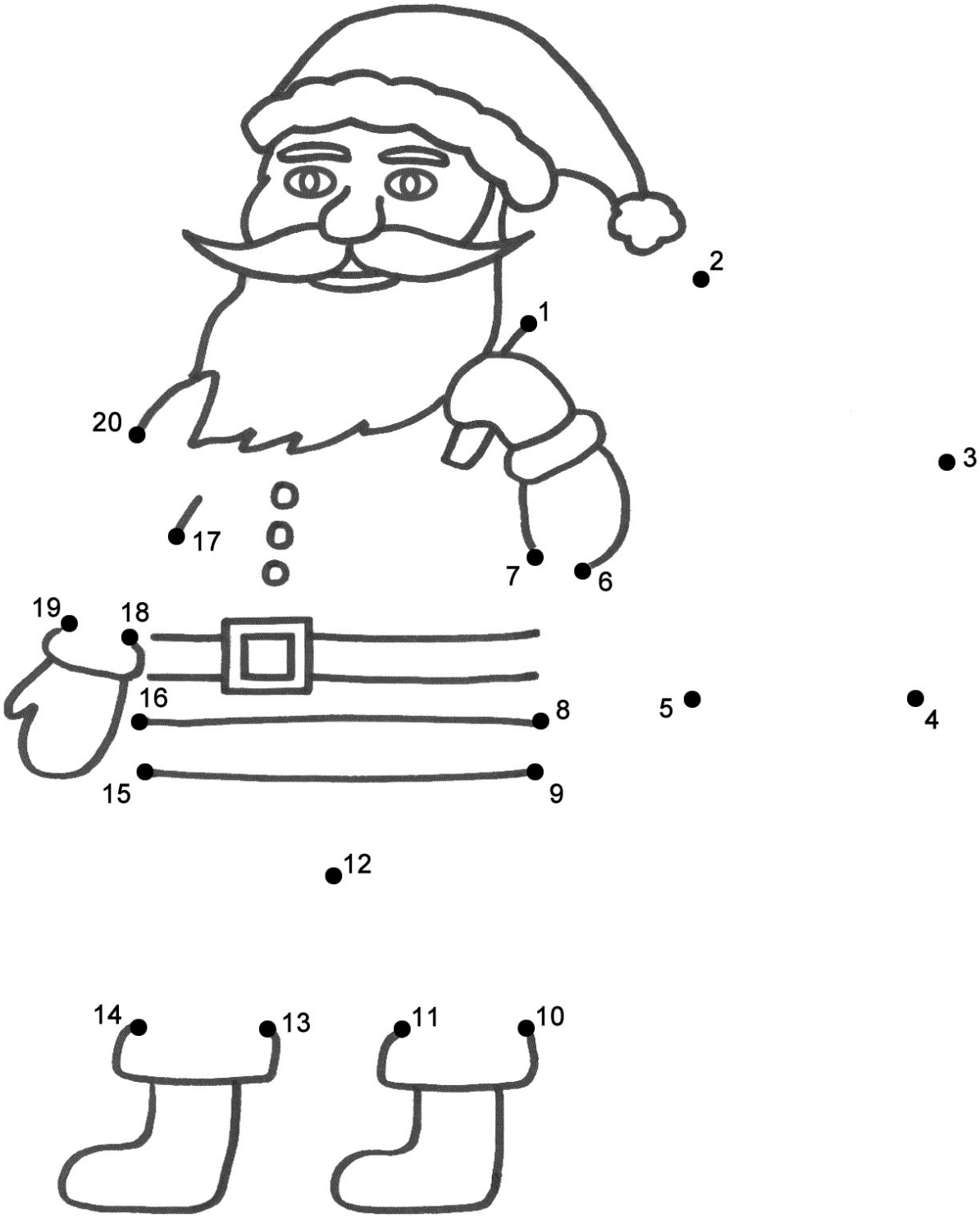

NAME _____

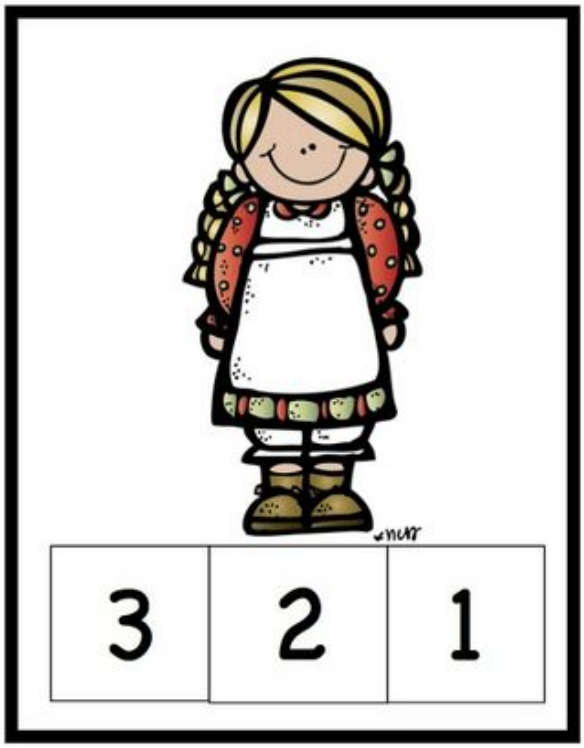

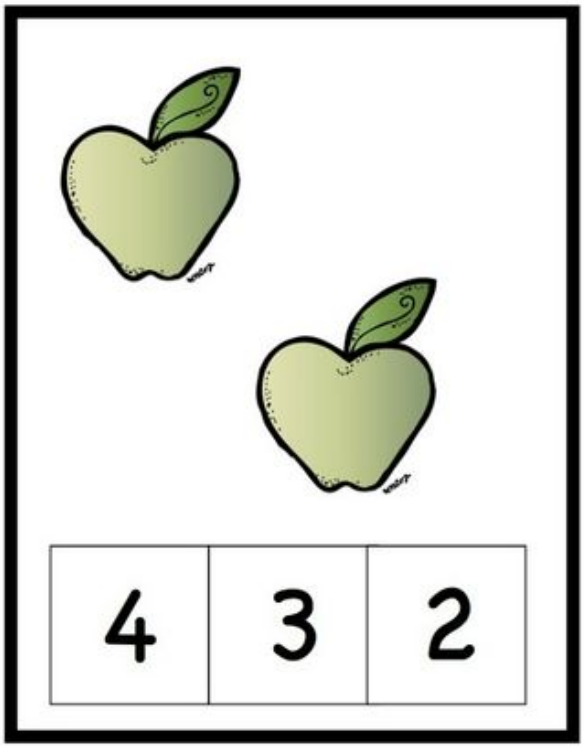

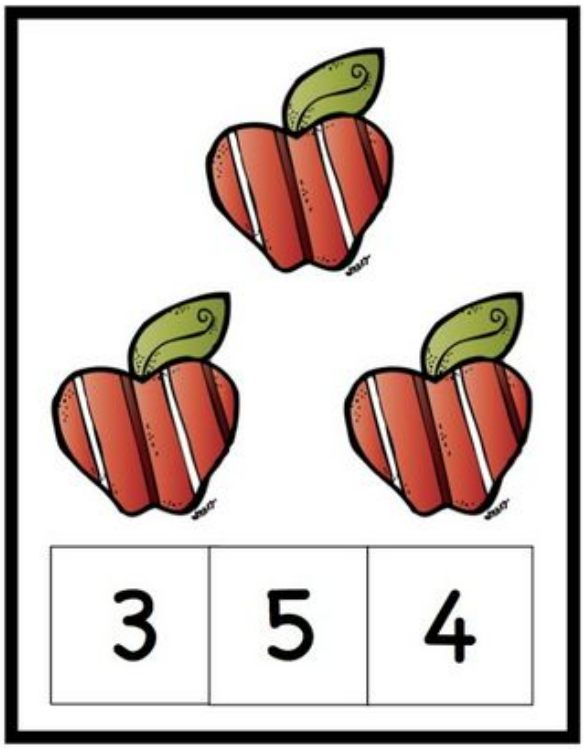

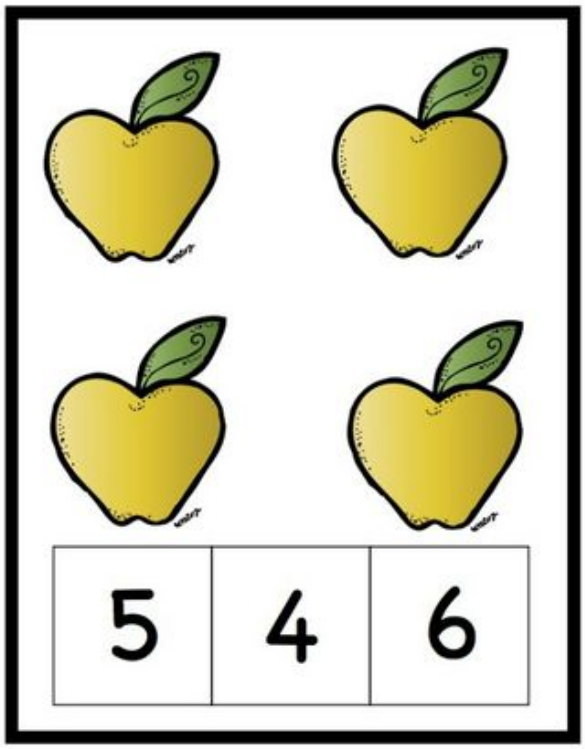

NAME _____

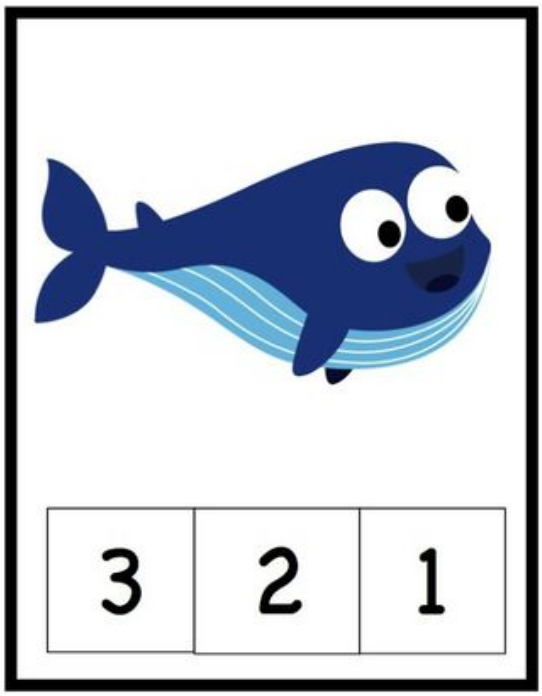

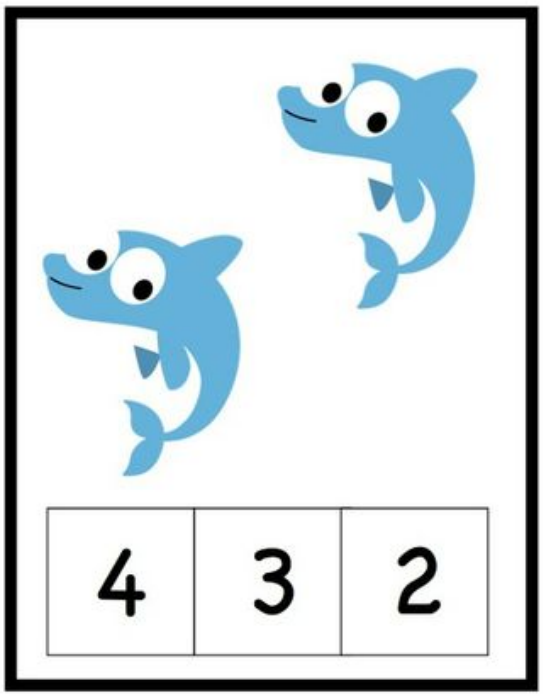

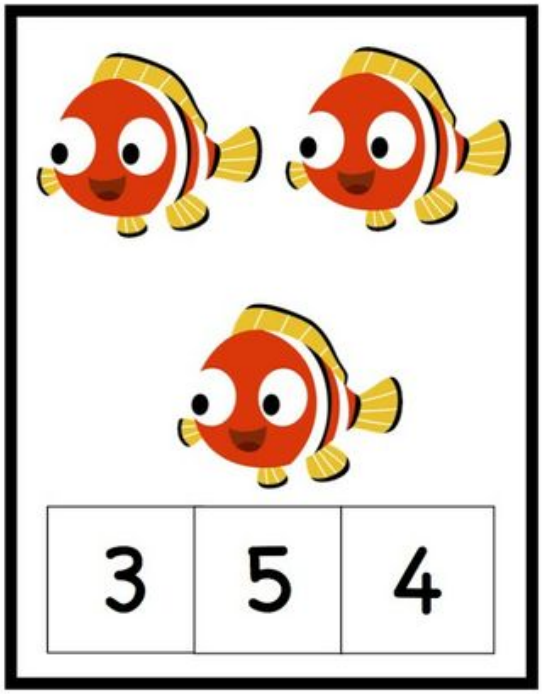

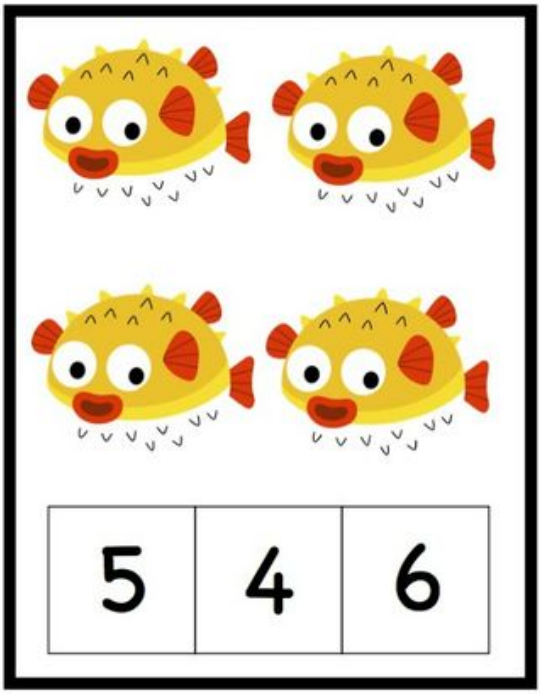

NAME _____

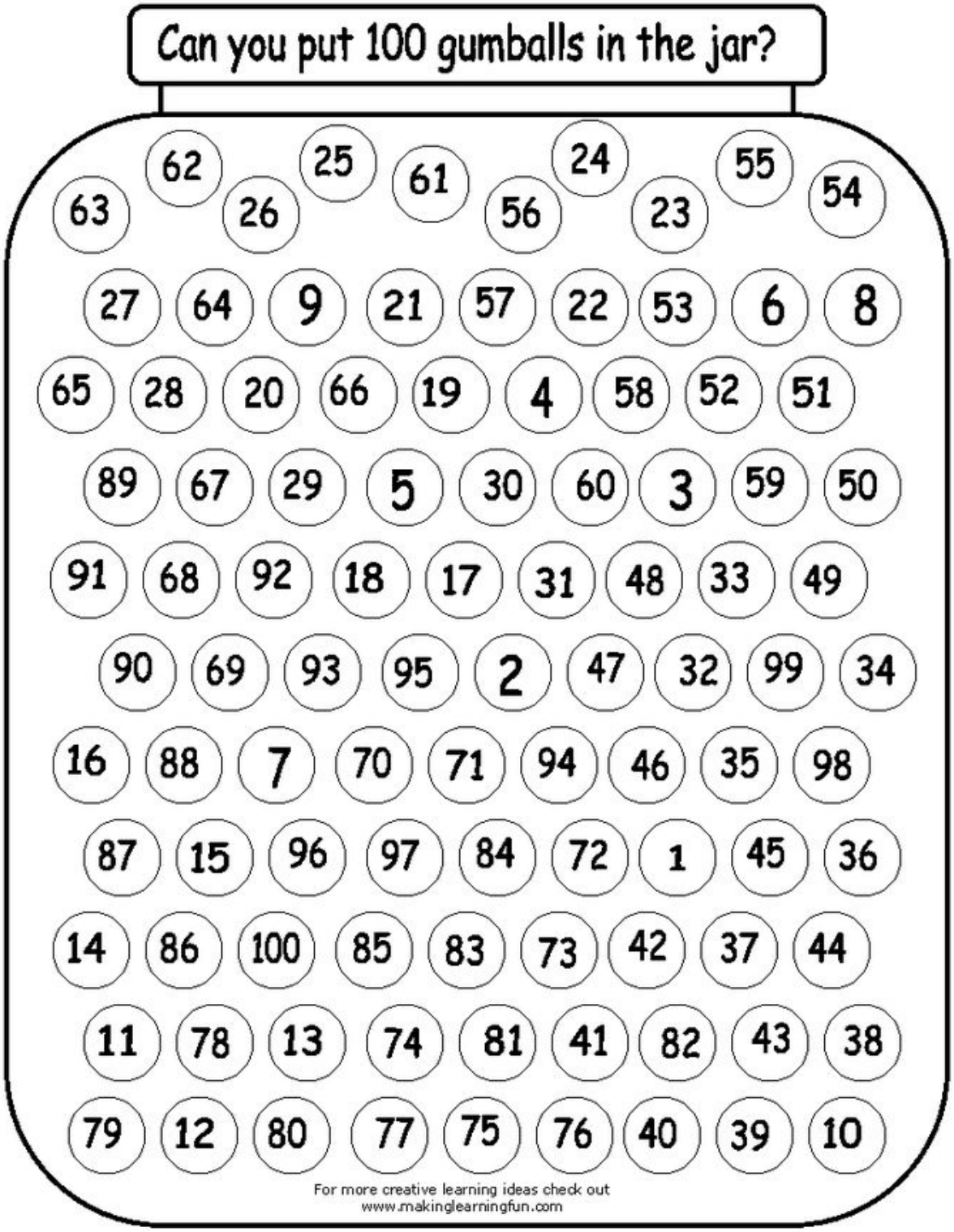
Can you put 100 gumballs in the jar?
62 25 61 24 55
63 26 56 23 54
27 64 9 21 57 22 53 6 8
65 28 20 66 19 4 58 52 51
89 67 29 5 30 60 3 59 50
91 68 92 18 17 31 48 33 49
90 69 93 95 2 47 32 99 34
16 88 7 70 71 94 46 35 98
87 15 96 97 84 72 1 45 36
14 86 100 85 83 73 42 37 44
11 78 13 74 81 41 82 43 38
79 12 80 77 75 76 40 39 10
For more creative learning ideas check out
www.makinglearningfun.com

NAME _____

MENTAL MATHS WORKSHEET
GRADE-1

Grade

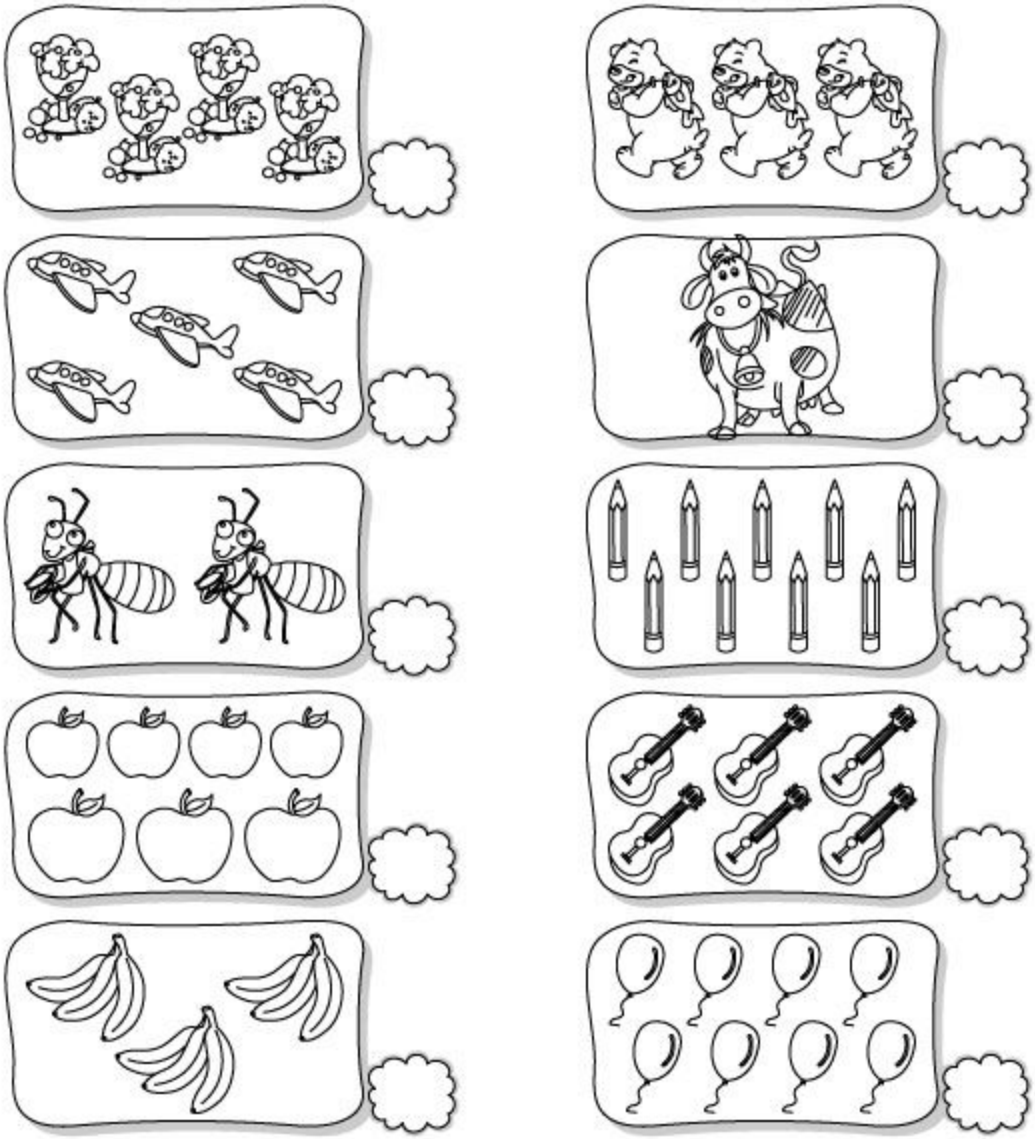

Count and write.

Date :.....

Name :.....

NAME _____

How many?

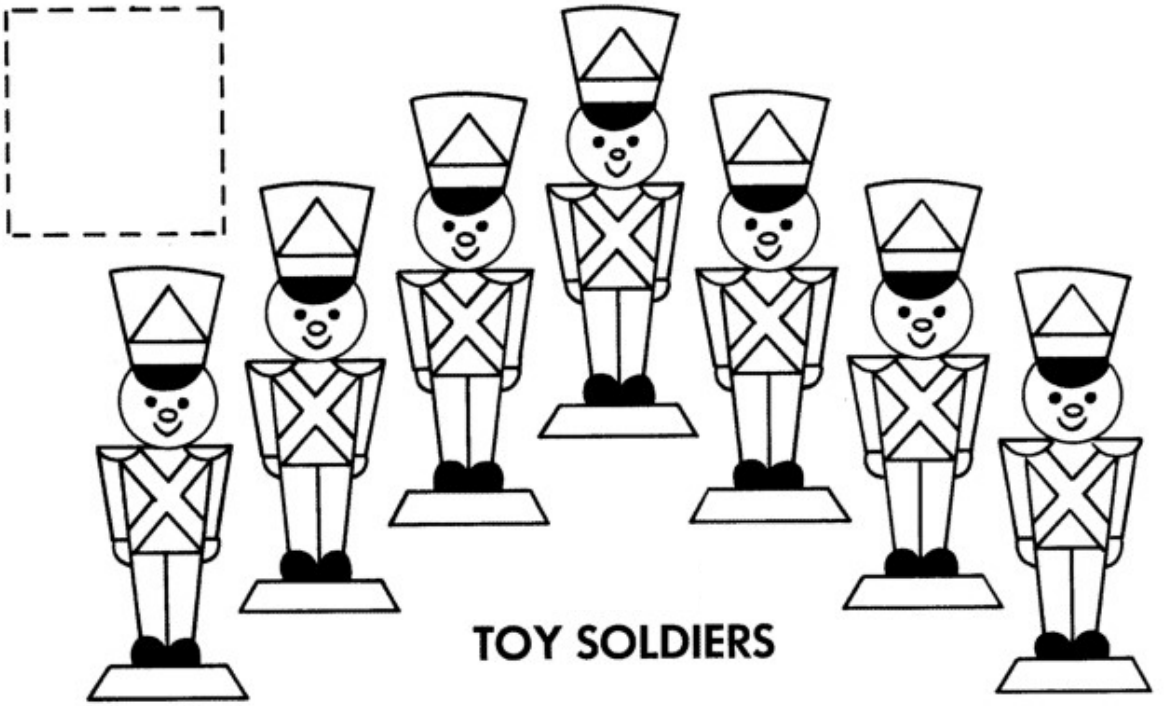

TOY SOLDIERS

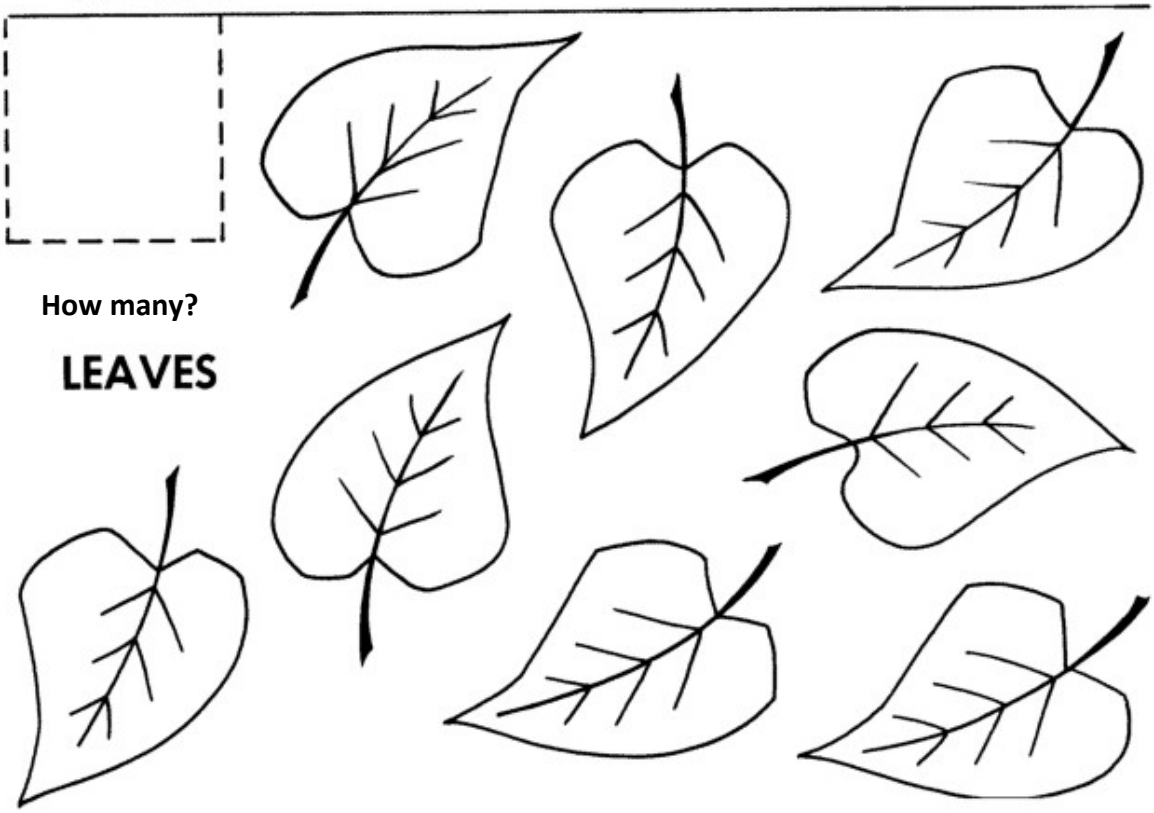

How many?

LEAVES

NAME _____

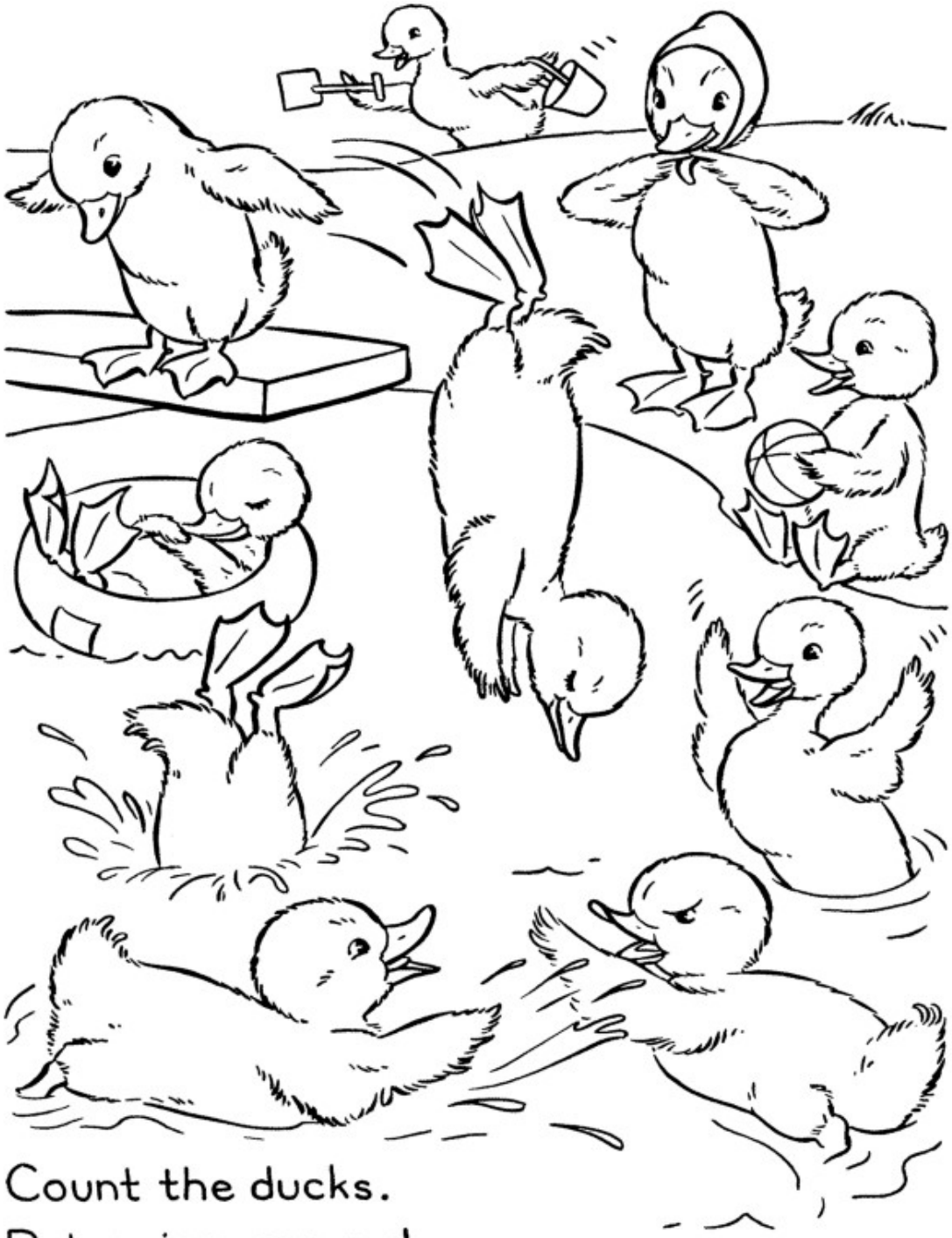

Count the ducks.
Put a ring around
the right number.

6 7 10 13 20

NAME _____

Missing Addend to 10

6 + ☐ = 10 ☐ + 7 = 10 8 + ☐ = 10

1 + ☐ =10 ☐ + 5 = 10 ☐ + 9 = 10

2 + ☐ = 10 4 + ☐ = 10 ☐ + 3 = 10

10 + ☐ = 10 ☐ + 8 = 10

NAME _____

Connect the dots

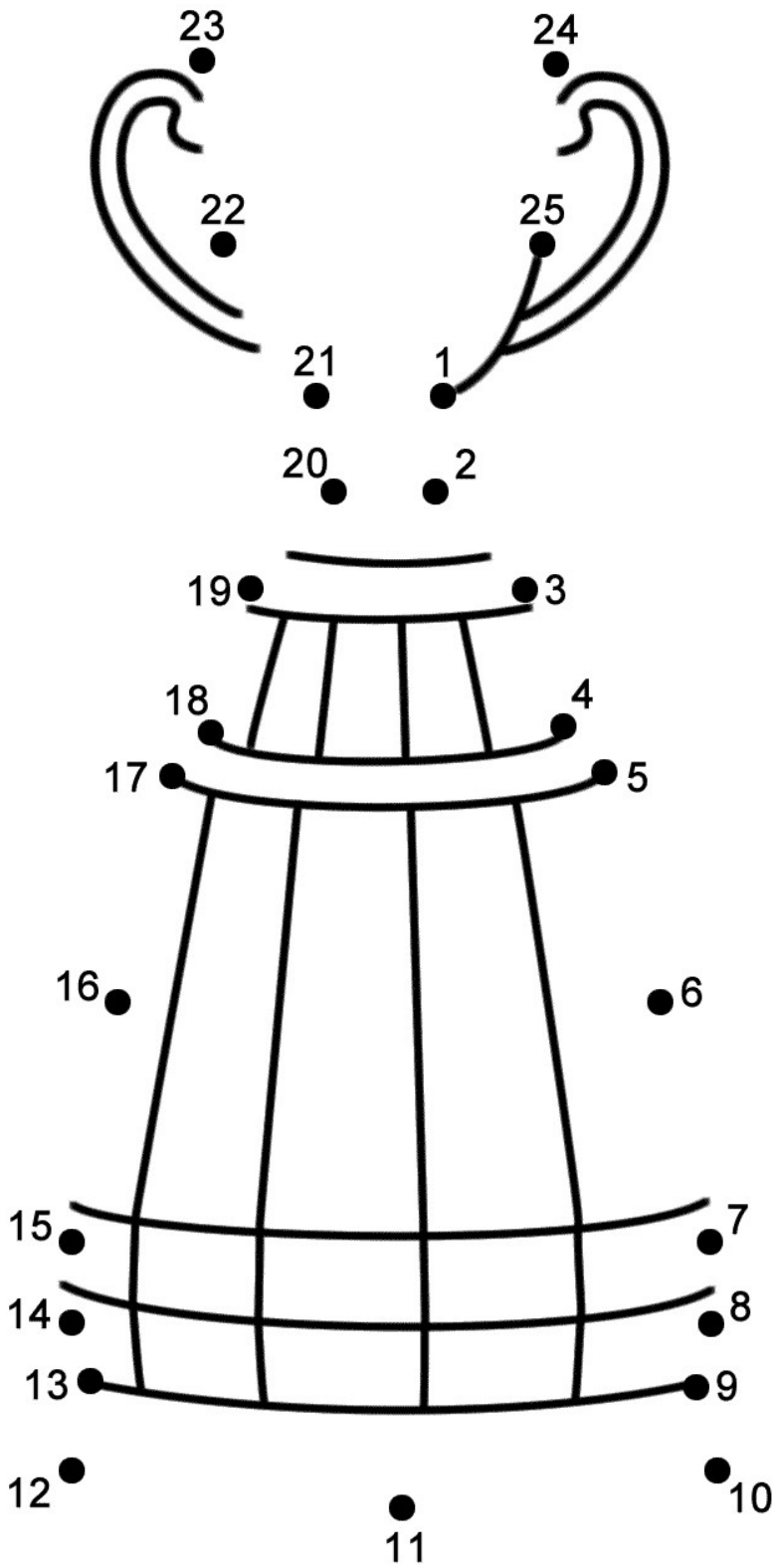

NAME _____